About Shapes

Ron Thomas & Shirley Sydenham

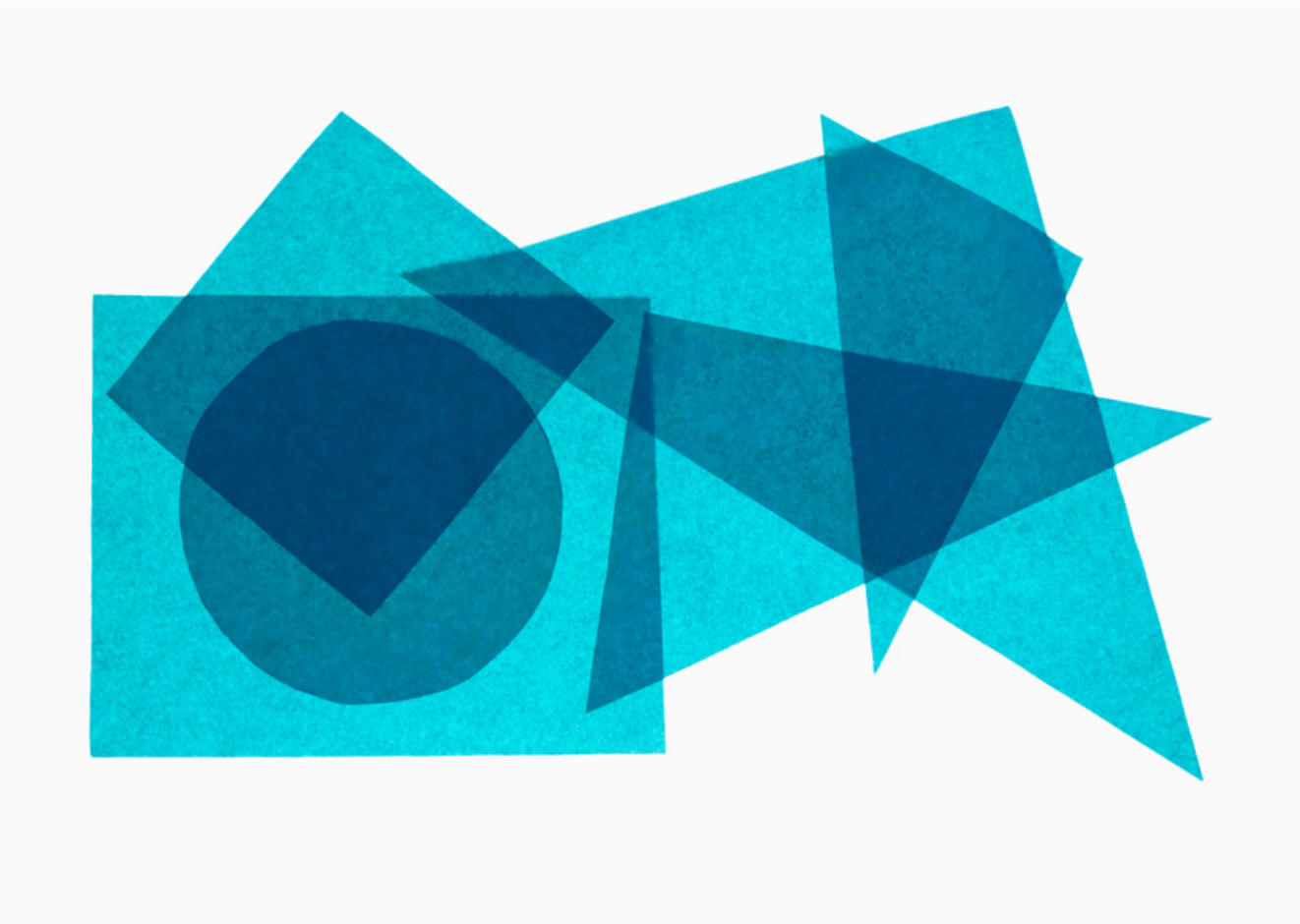

a kidcyber book

 © 2020

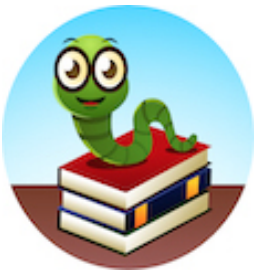

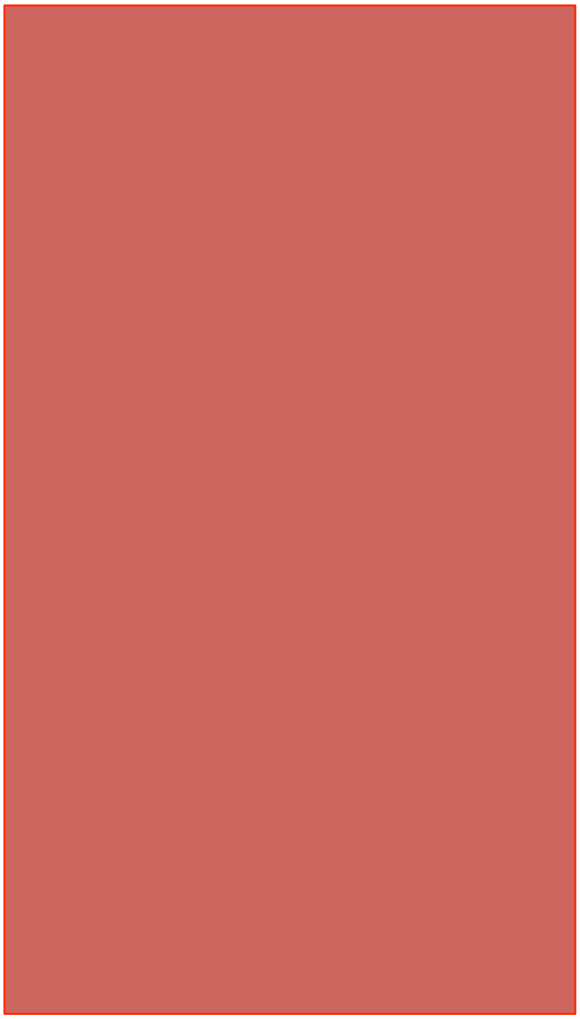

How many sides does the red shape have?

It's a **rectangle.**

It's a red rectangle.

All rectangles have four sides.

Two long sides are the same, and two short sides are the same.

Here is another rectangle.

It's a blue rectangle.

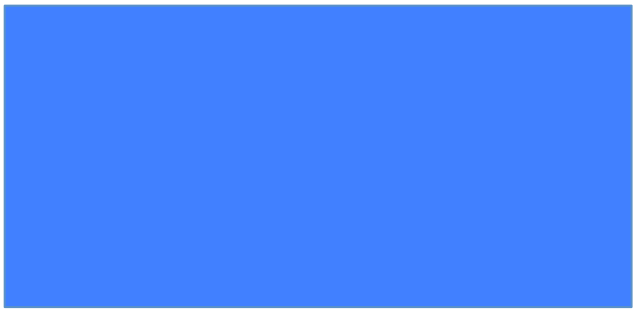

How many sides does the blue rectangle have?

© 2020

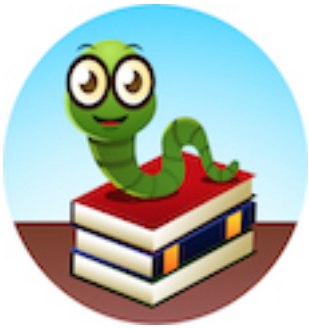

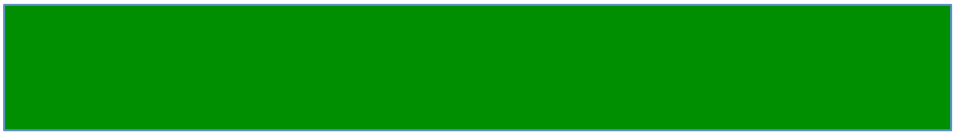

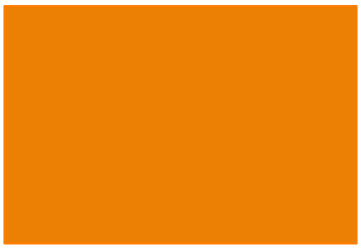

These are rectangles too.

How many are there?

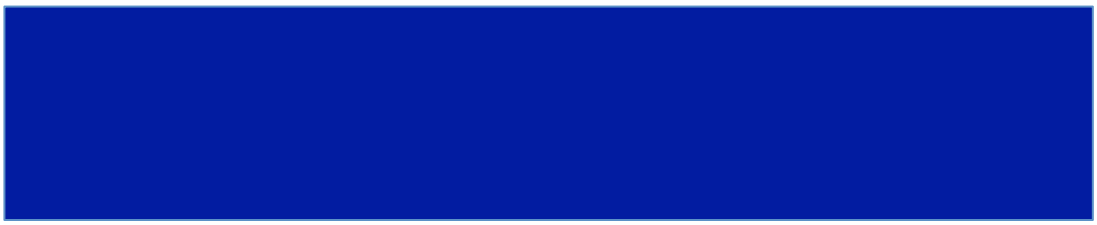

How many sides does each rectangle have?

All rectangles have four sides.

© 2020

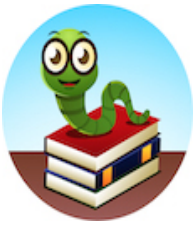

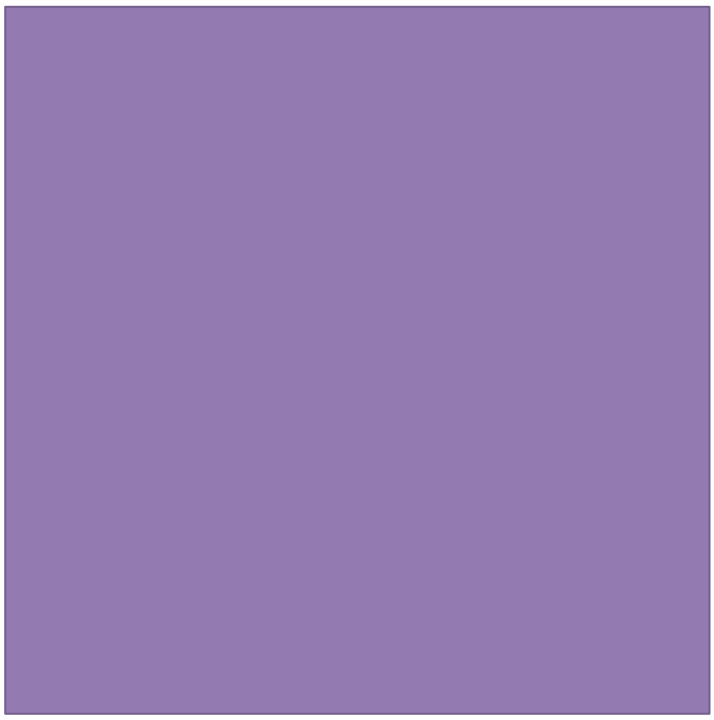

How many sides does the purple shape have?

It's a purple **square.**

All squares have four sides.

All the sides are the same size.

A square has four **equal** sides.

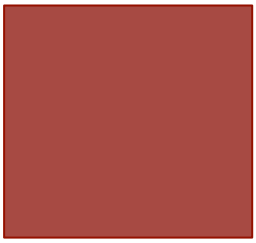

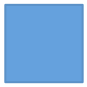

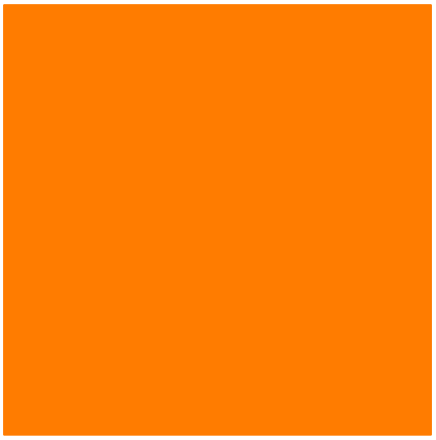

These are squares too.

© 2020

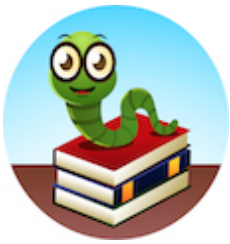

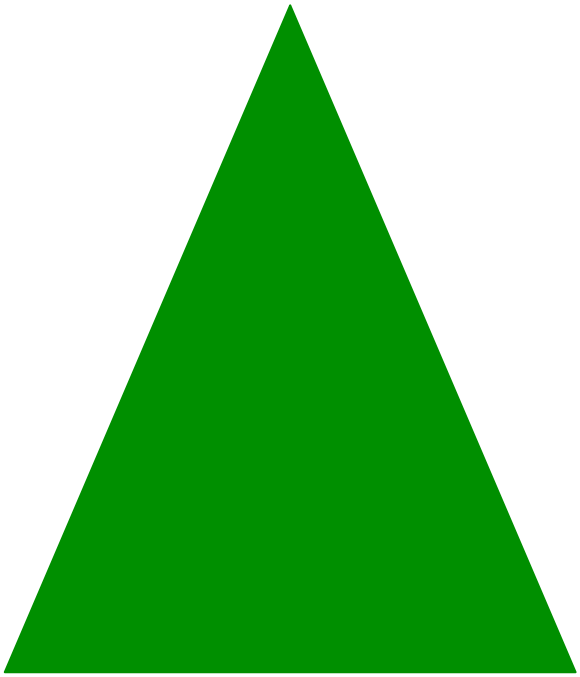

How many sides does the green shape have?

It's a **triangle.**

It's a green triangle.

All triangles have three sides.

These are all triangles too.

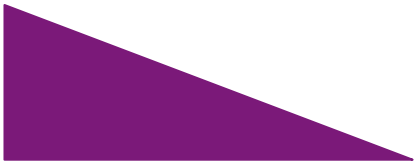

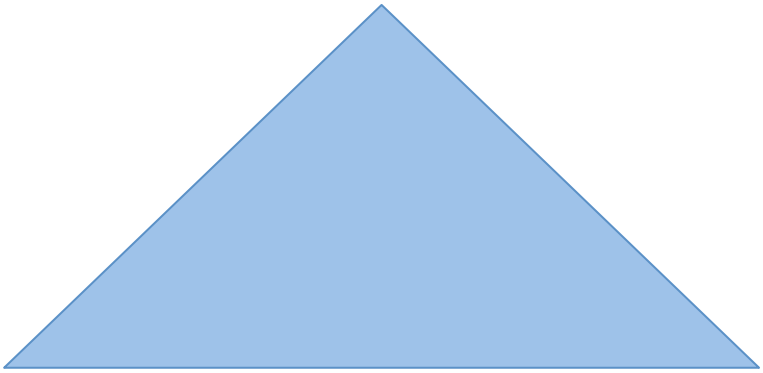

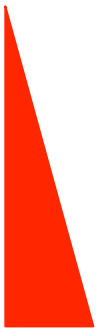

They all have three sides.

How many triangles are on this page there?

© 2020

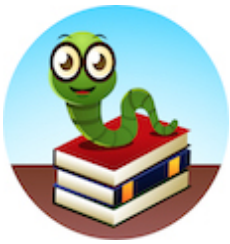

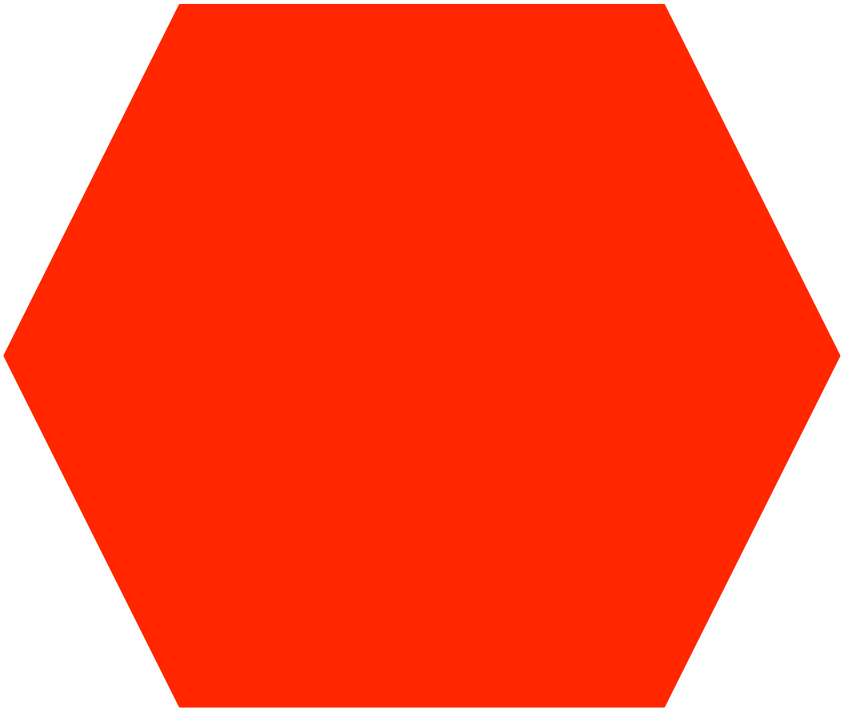

How many sides does the red shape have?

It's a **hexagon**.

It's a red hexagon.

All hexagons have six sides

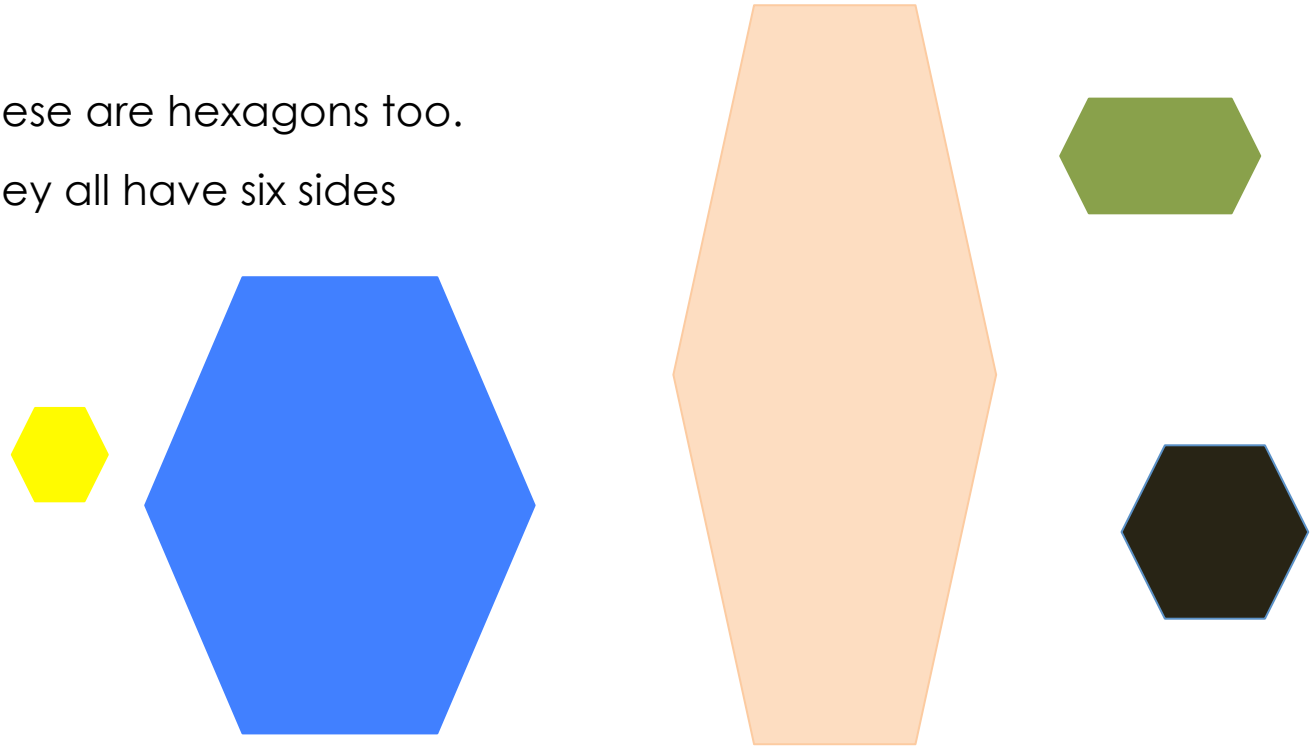

These are hexagons too.

They all have six sides

How many hexagons are on this page?

© 2020

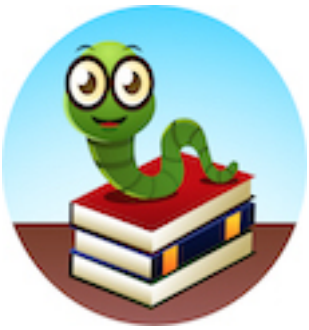

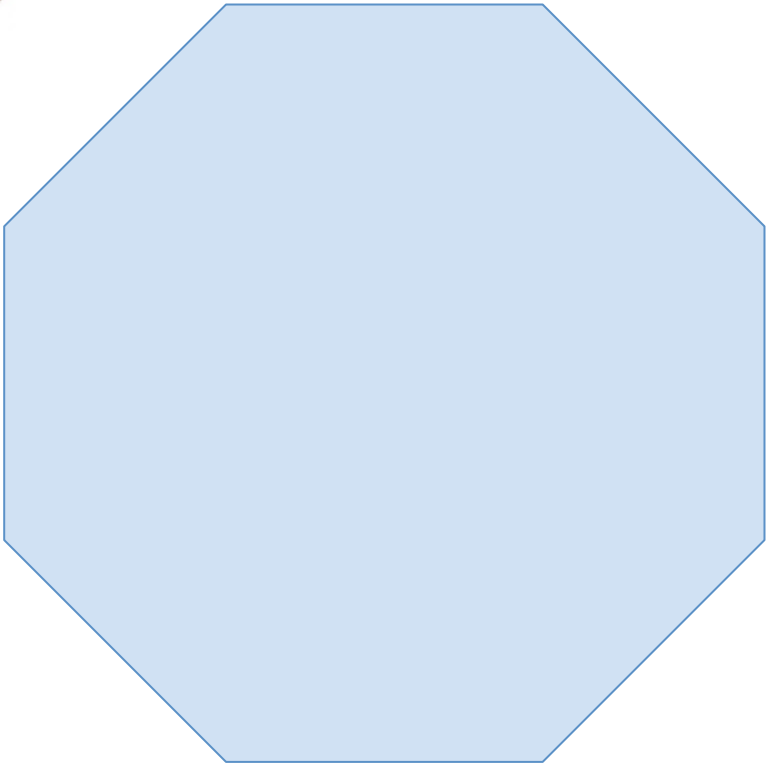

How many sides does the blue shape have?

It's an **octagon.**

It's a blue octagon.

All octagons have eight sides.

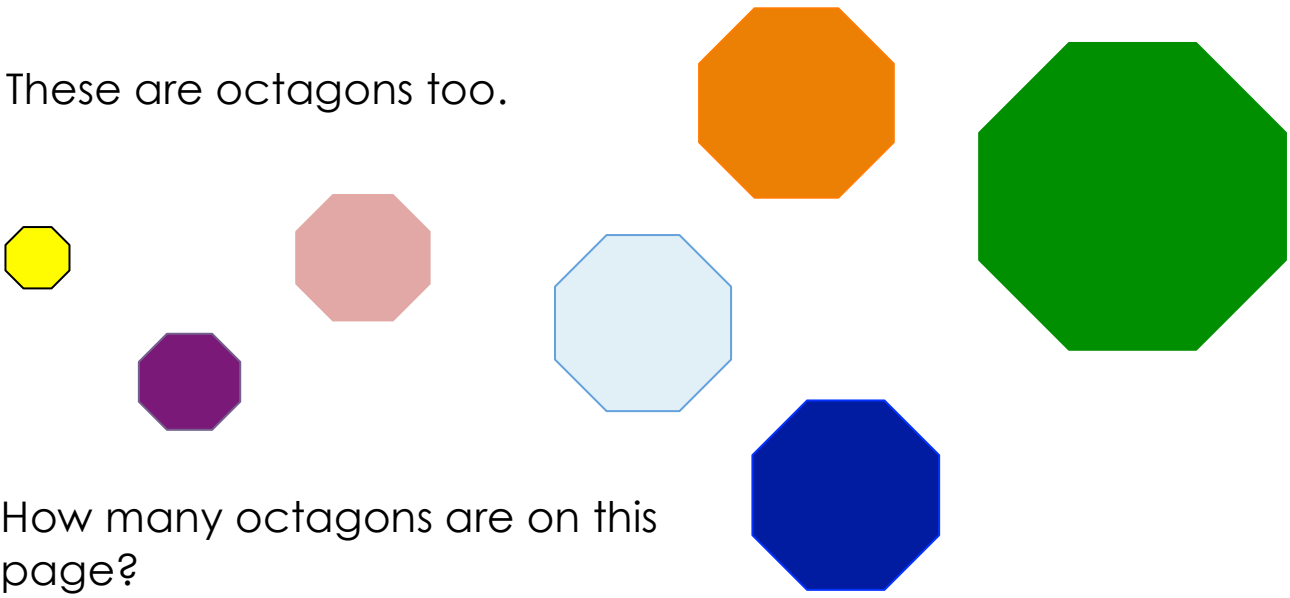

These are octagons too.

How many octagons are on this page?

© 2020

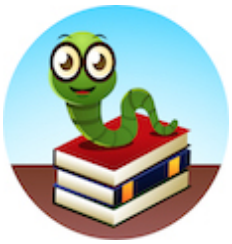

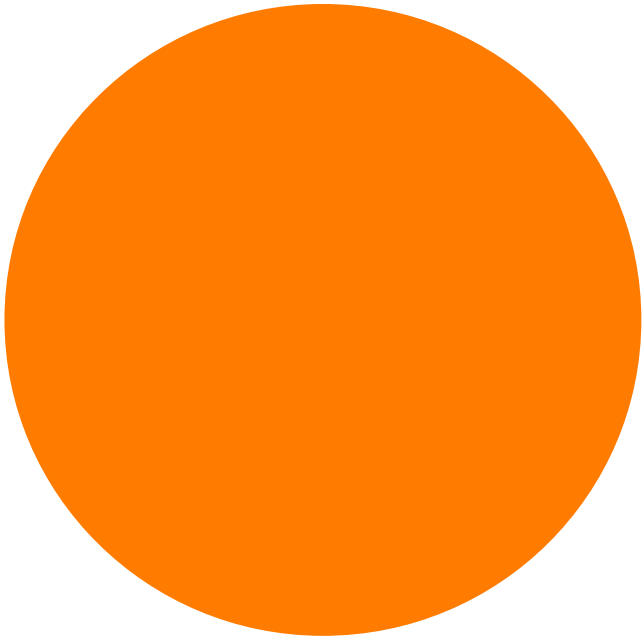

How many sides does the orange shape have?

It's a **circle**.

It's an orange circle.

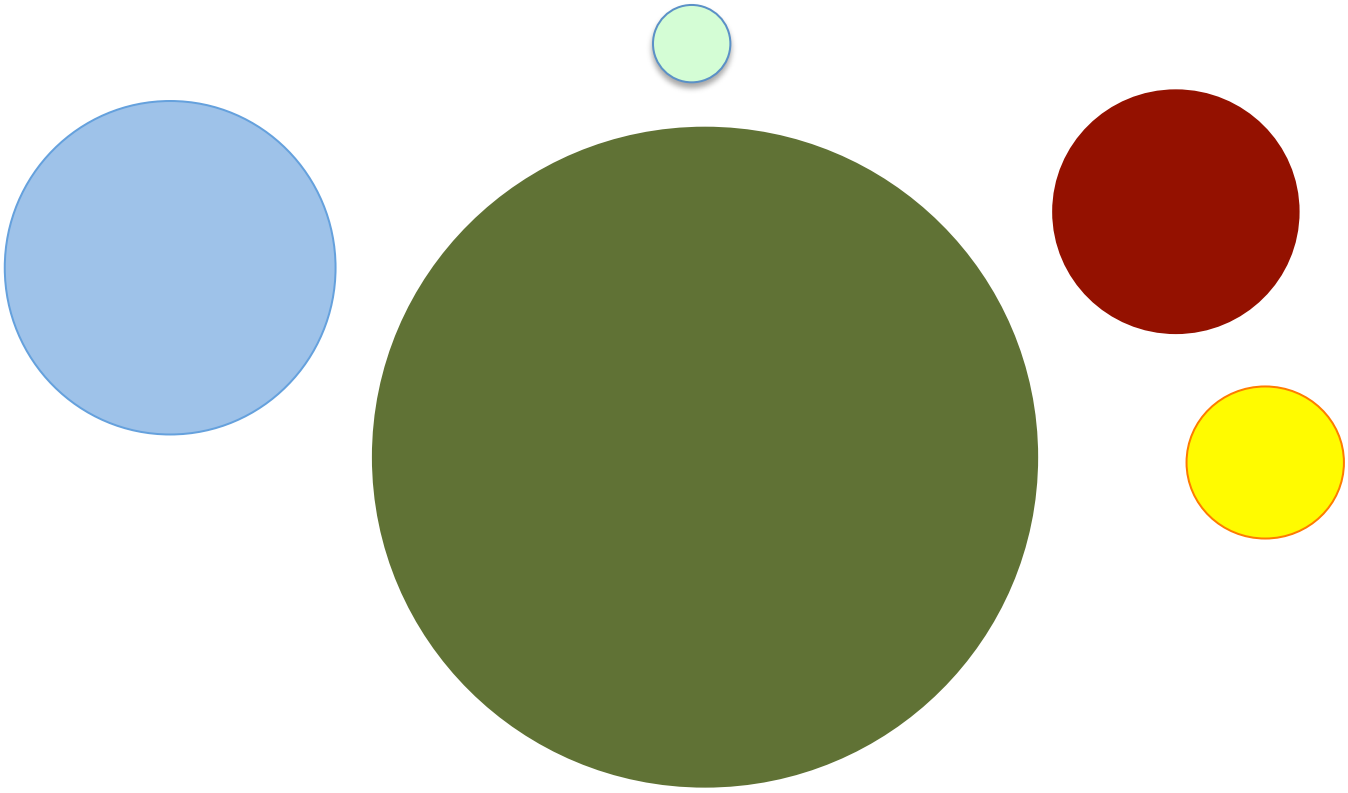

These are circles too.

How many circles are on this page?

© 2020

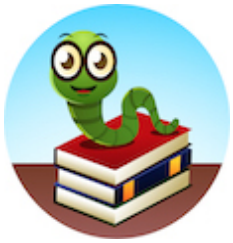

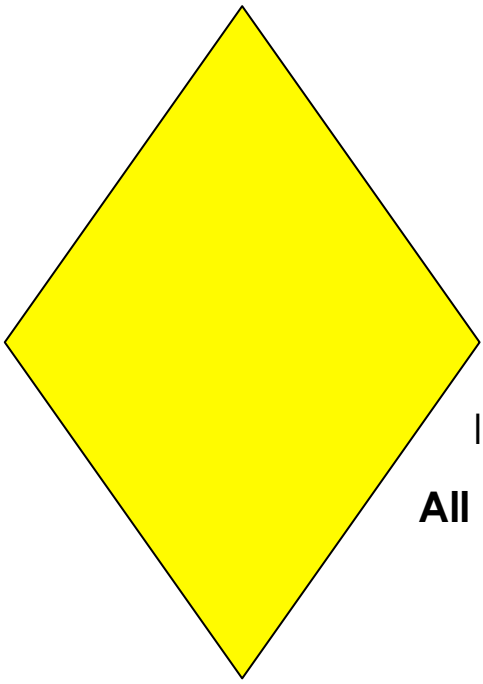

How many sides does the yellow shape have?

It's a **diamond.**

It's a yellow diamond.

All diamonds have four sides

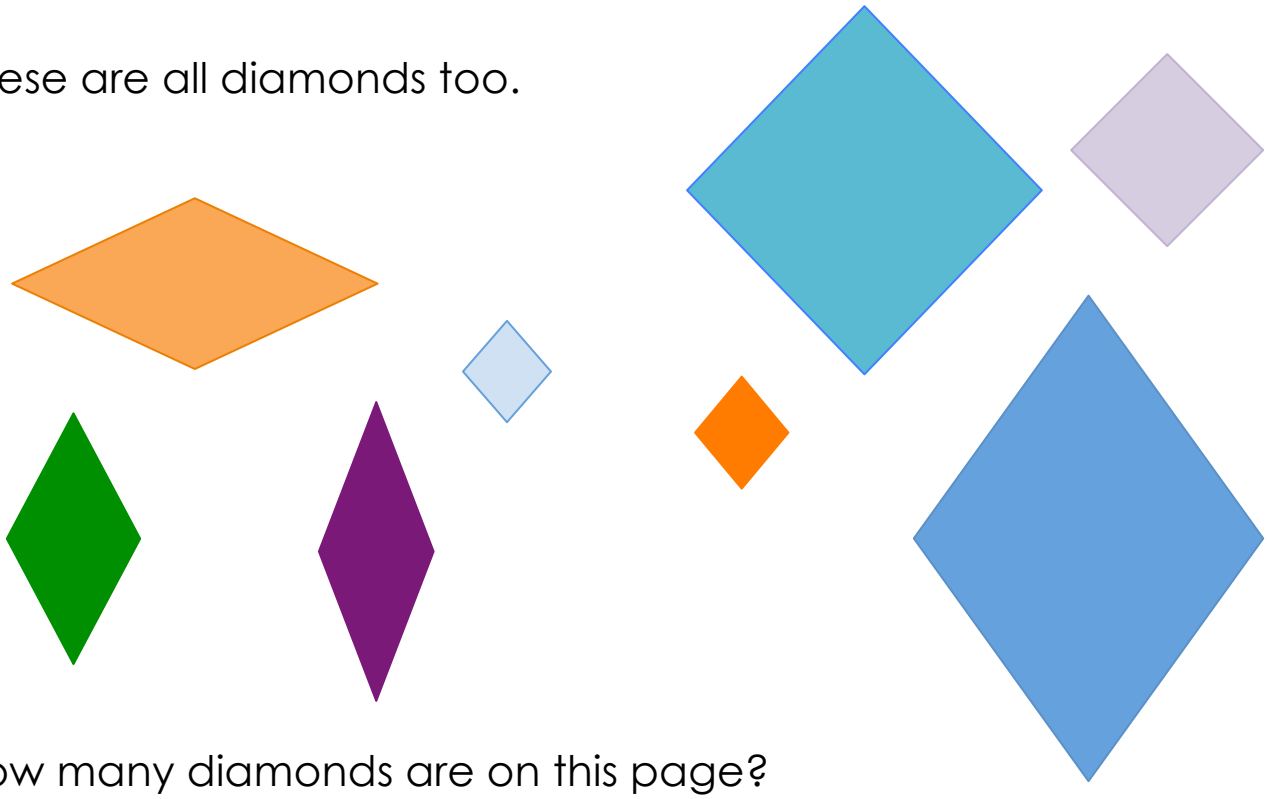

These are all diamonds too.

How many diamonds are on this page?

© 2020

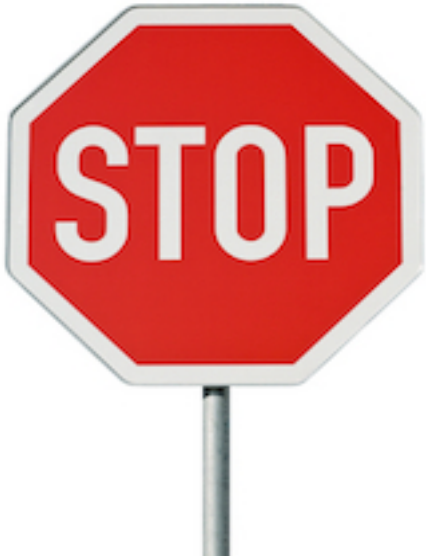

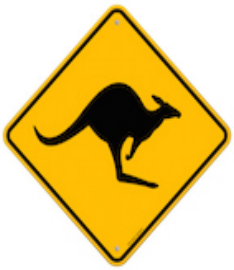

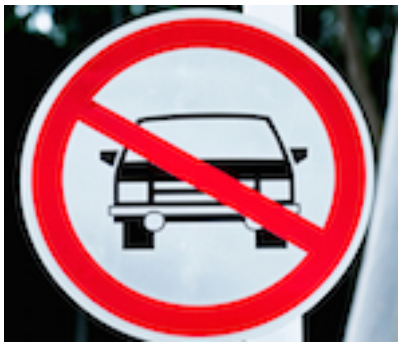

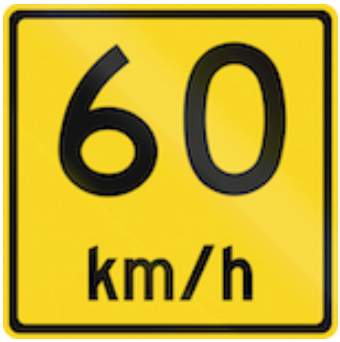

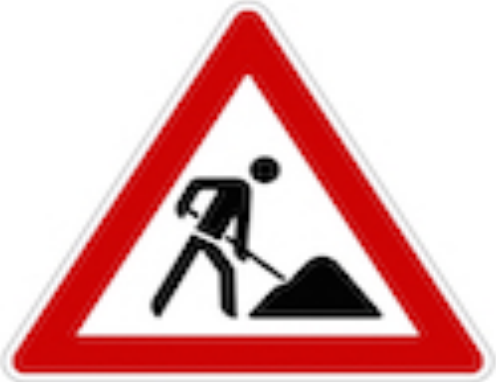

What shapes are these signs?

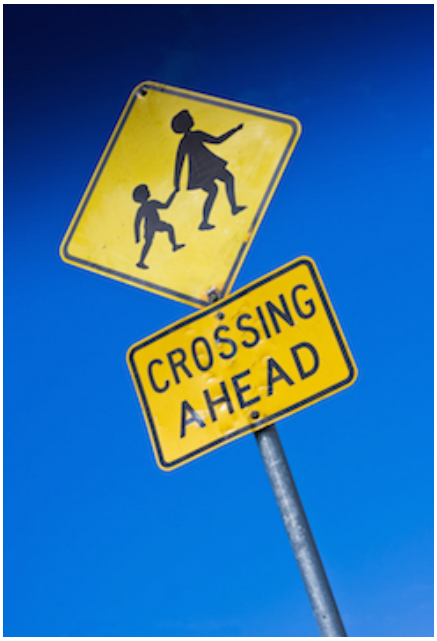

Do you know what they mean?

 © 2020

About Shapes

a kidcyber book

Ron Thomas & Shirley Sydenham

© kidcyber 2020

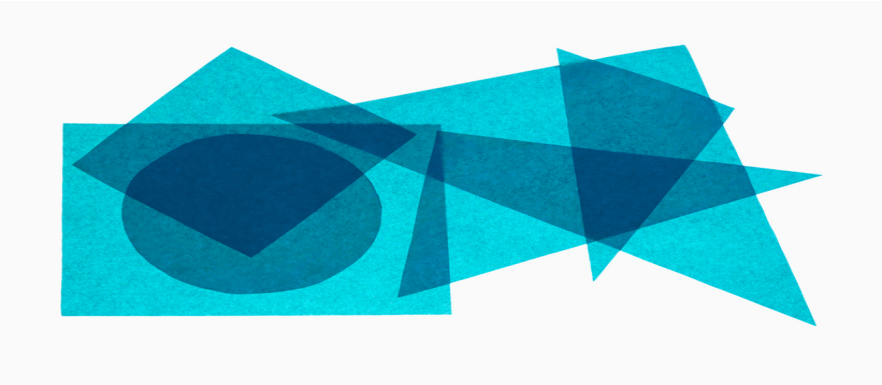

All images © iStock/Getty Images